An egg becomes a frog

1.

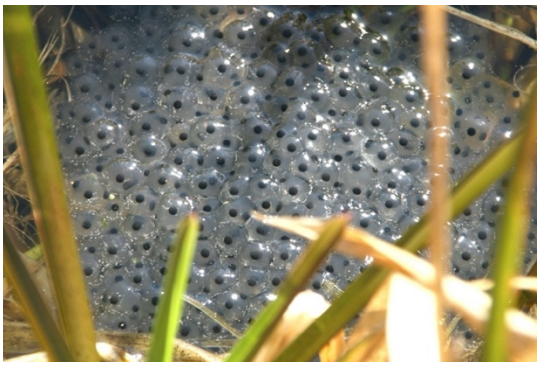

What does the picture show and where would you find it?

2.

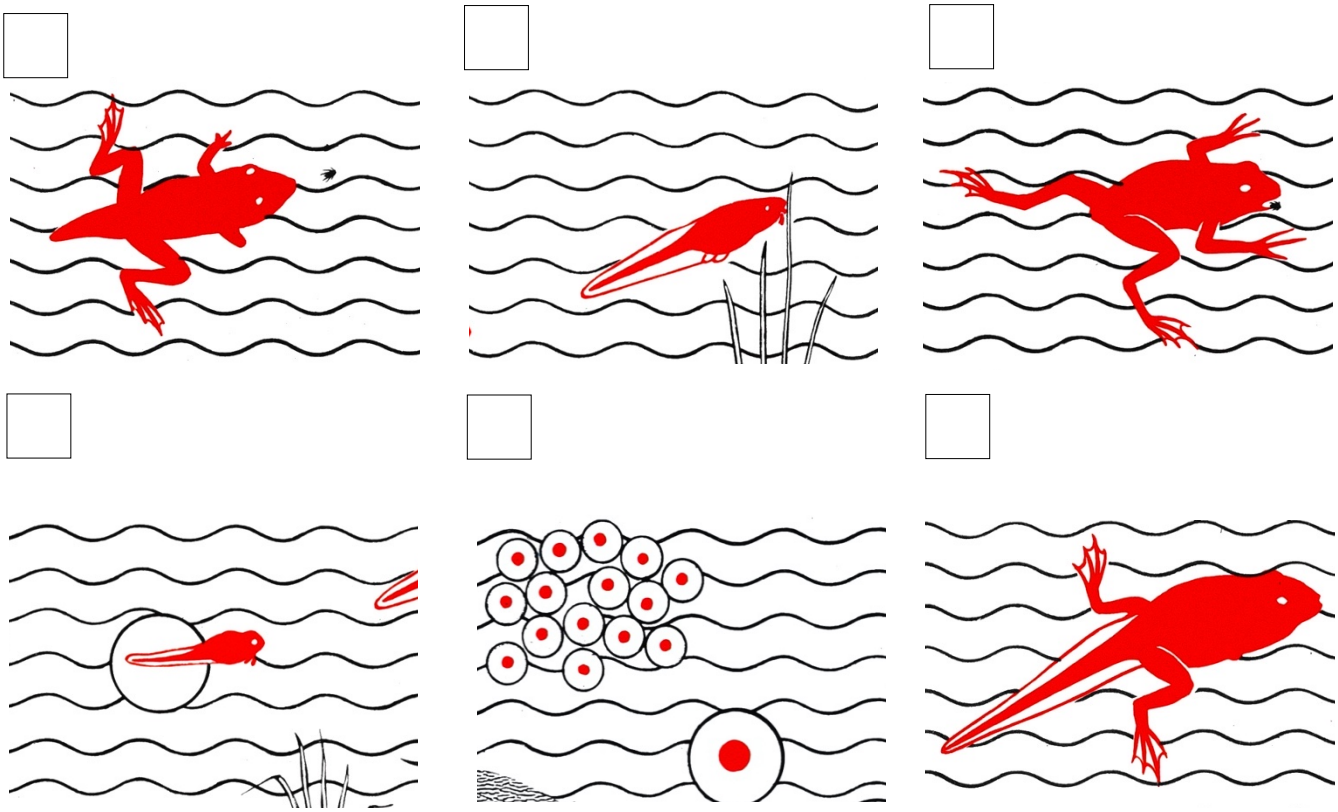

Can you put these into the correct order?

3.

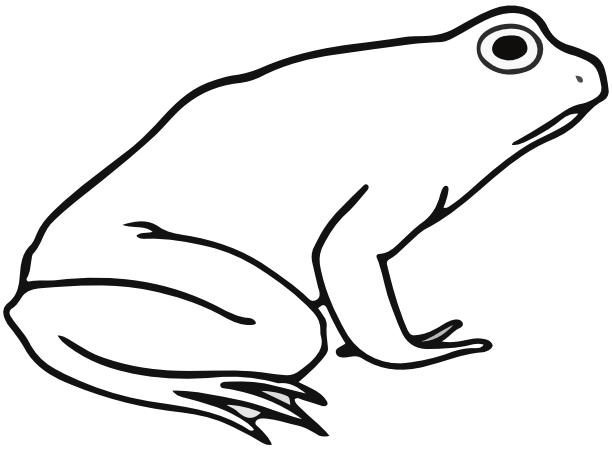

Label which parts of the frog's body help it swim.